1.

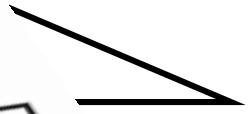

Calcu[illegible] the area of this shape.

..... (2 marks)

2.

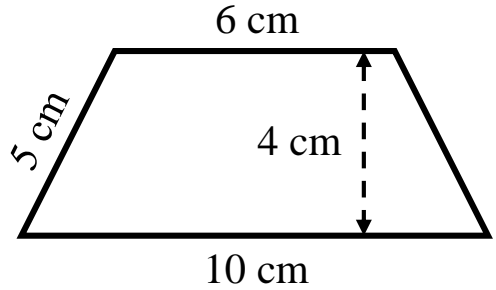

Calculate the area of this shape.

..... (2 marks)

3.

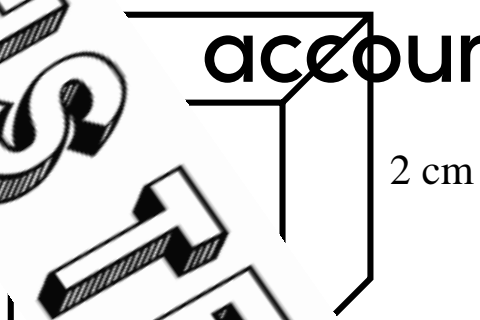

Calculate t[illegible] face area of the cube below.

Volume = ...

Surface area = ...
(5 marks)

3.

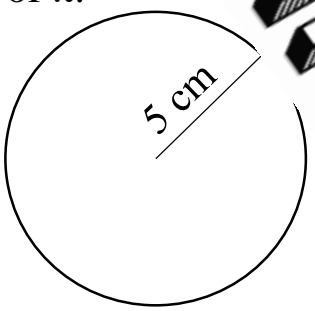

Calculate the area of this circle.
Leave your answer in terms of π.

..... [illegible]arks)

4. Is it possible to make a right angle triangle with sides of [illegible].

..... (2 marks)

MATHS TEACHER HUB
Available from my TES account

5.

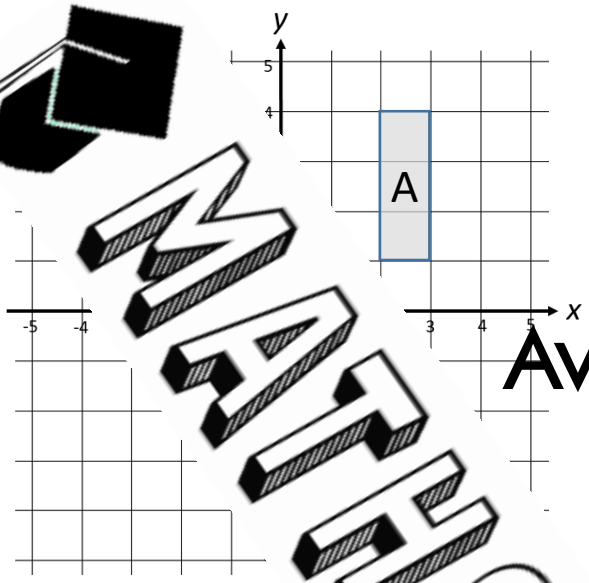

Reflec ape A in the line x axis

6.

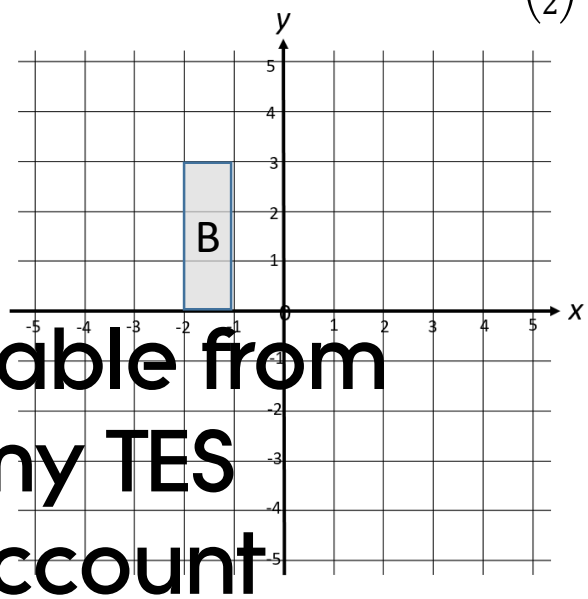

Translate shape B by the vector $\begin{pmatrix} 5 \\ 2 \end{pmatrix}$

(2 marks)

7.

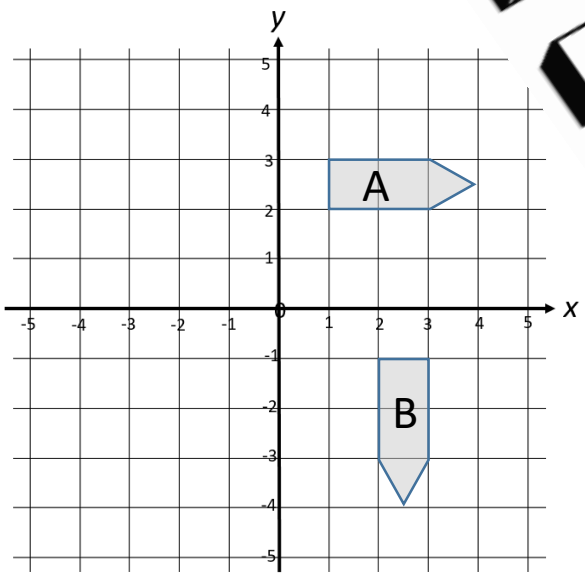

Describe the single tra from shape A to B.

(2 marks)

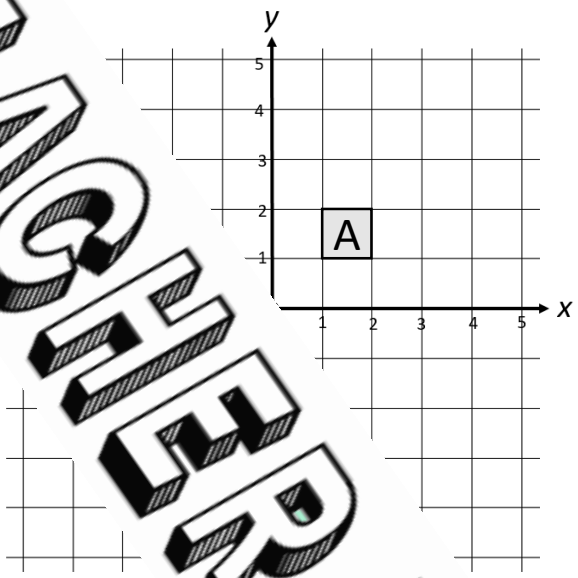

Enlarge shape A by scale factor 2 the center (0 , 0)

arks)

Score =

MATHS TEACHER HUB
Available from my TES account